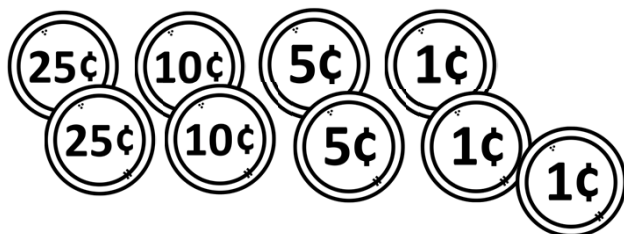
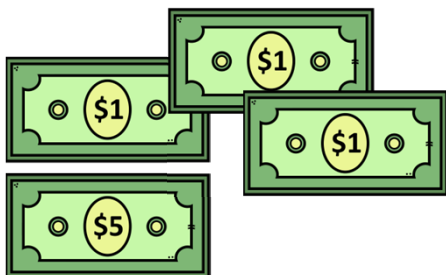



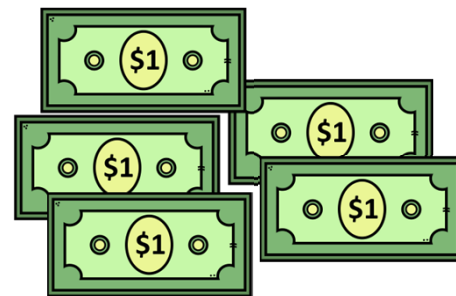
Compare the Values to \$10.00

Circle the = if the amounts are the same, > greater than or < less than
How much money is in each pile?

1





=
<
>




How much? _____

How much? _____

2




=
<
>




How much? _____

How much? _____

3



=
<
>



How much? _____

How much? _____